Name : _____ Score : _____

Teacher : _____ Date : _____

Visual Addition

Draw shapes to find the sum in each addition equation.

1)

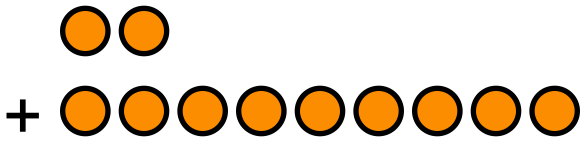

_____

__2__ + __9__ = _____

2)

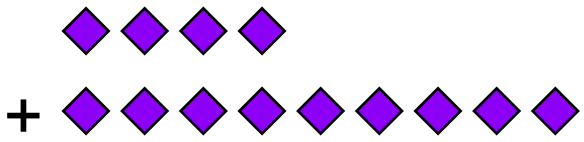

_____

__4__ + __9__ = _____

3)

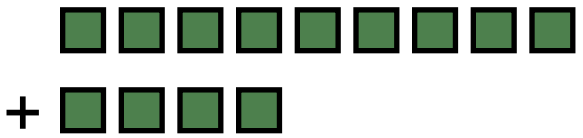

_____

__9__ + __4__ = _____

4)

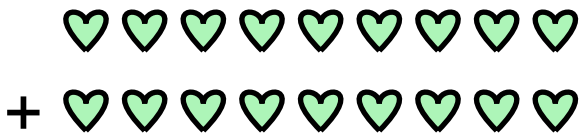

_____

__9__ + __9__ = _____

5)

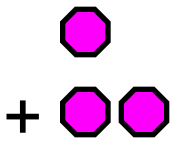

_____

__1__ + __2__ = _____

6)

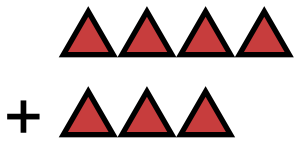

_____

__4__ + __3__ = _____

Math-Aids.Com
Addition Worksheets

Name : _____ Score : _____

Teacher : _____ Date : _____

Visual Addition

Draw shapes to find the sum in each addition equation.

1)

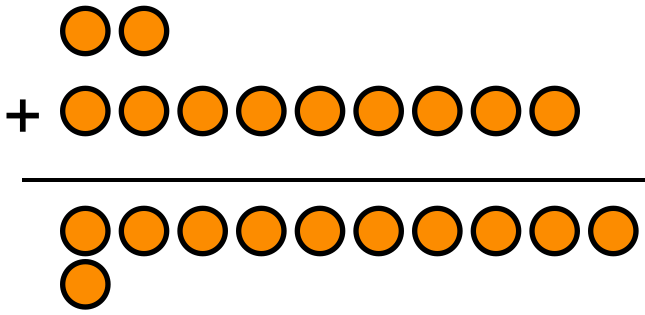

2 + 9 = 11

2)

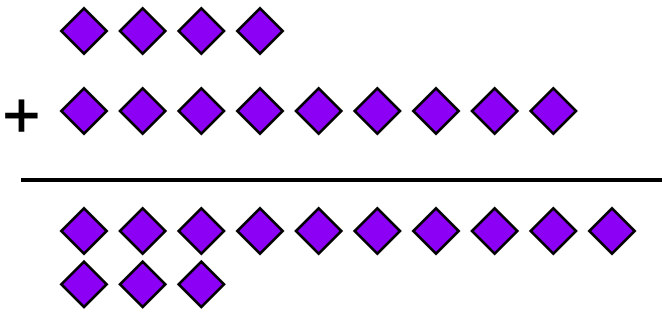

4 + 9 = 13

3)

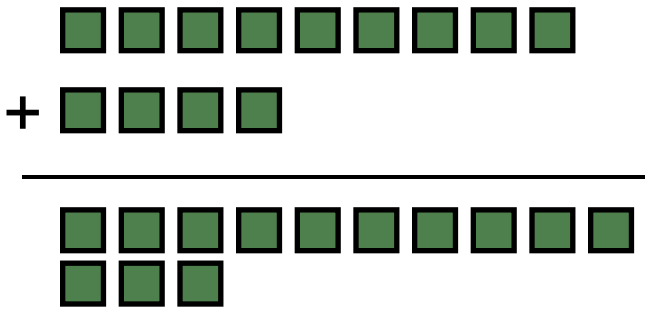

9 + 4 = 13

4)

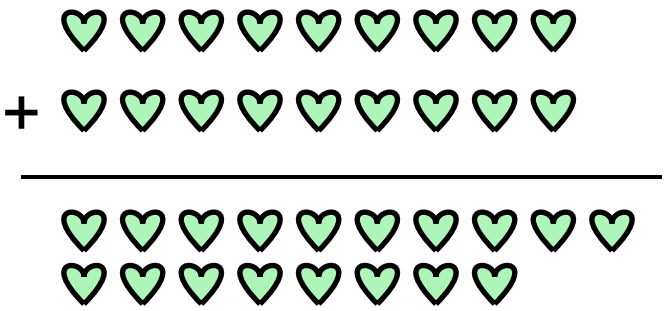

9 + 9 = 18

5)

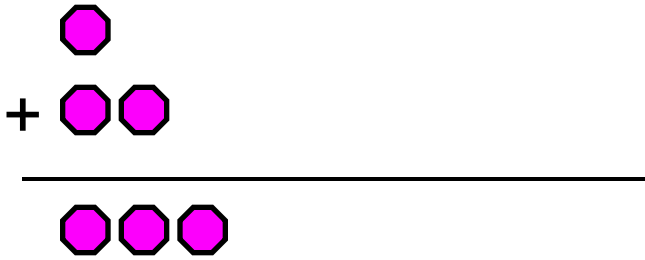

1 + 2 = 3

6)

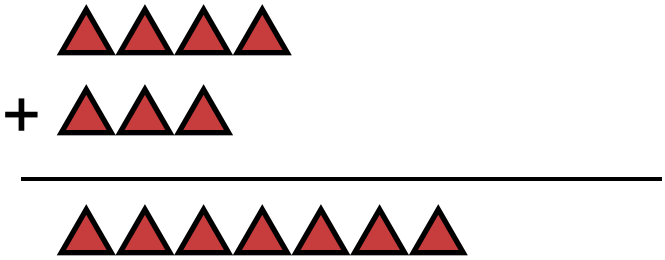

4 + 3 = 7

Math-Aids.Com
Addition Worksheets